Year 4 Maths 20/07/20

Read each question carefully and explain your answers below.

Number and Place Value Maths Mastery

1.

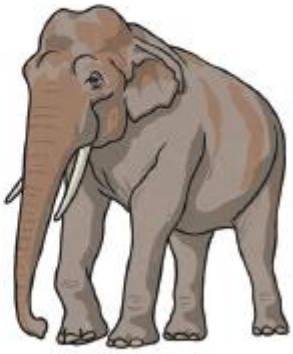

Which number is the odd one out?
   Explain your reasons.

1330	1015
2941	3645

Number and Place Value Maths Mastery

2.

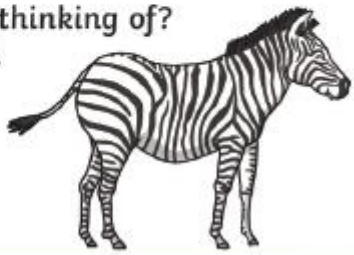

I'm thinking of a number.
   I halve it.
   I divide it by 7.
   I subtract 4.
   My answer is 16 ÷ 4
   What number was I thinking of?
   Explain your answer.

Number and Place Value Maths Mastery

3.

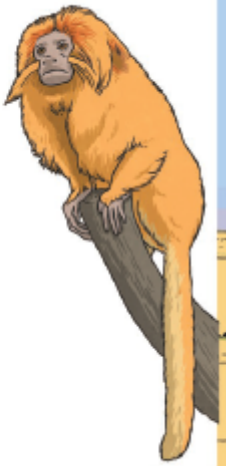

If I start counting in tens from 20, the nineteenth number will be 200.

Is this correct?
Explain how you know.
What will the 100th number be?

Number and Place Value Maths Mastery

4.

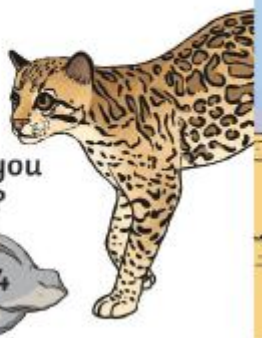

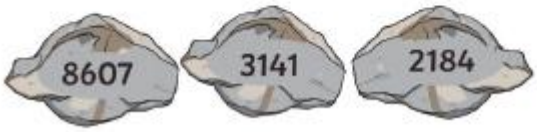

5510 is 5 thousands 5 hundreds and 1 ten. It is also:
551 tens
55 hundreds and 1 ten
5 thousands and 510 ones

How many different ways can you show the numbers on the rocks?

Number and Place Value Maths Mastery

5. What numbers should be in the gaps?

□2□	520	□8□
× 4	× □	× 6
1716	4160	1122

Number and Place Value Maths Mastery

6.

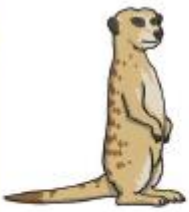

The meerkat says that the multiplication calculations all have the same answer as

3 x 2 x 9

Is he correct? Tell him how you know.

2 x 27
6 x 3 x 3
9 x 3 x 2
6 x 2 x 4
6 x 9

7. Sid the Snake has these numbers.

9 0 4 2 1

He says the smallest number he can make with them using each number once is

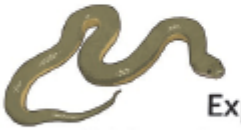

29 140

Is he correct?

Explain your reasons.

Tell him what the largest number he could make would be.

twinkl.co.uk